國中技藝技賽土木建築群術科題庫

題庫 1-線條等分

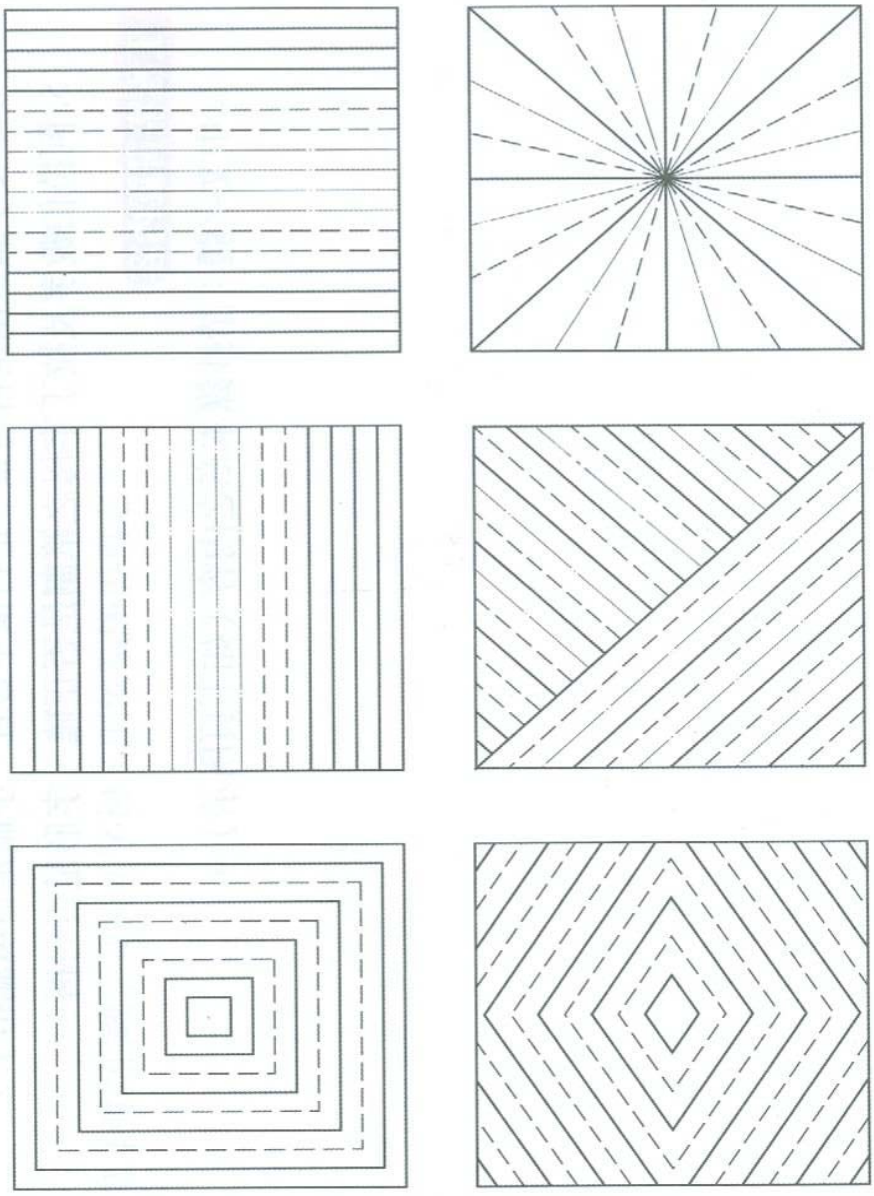

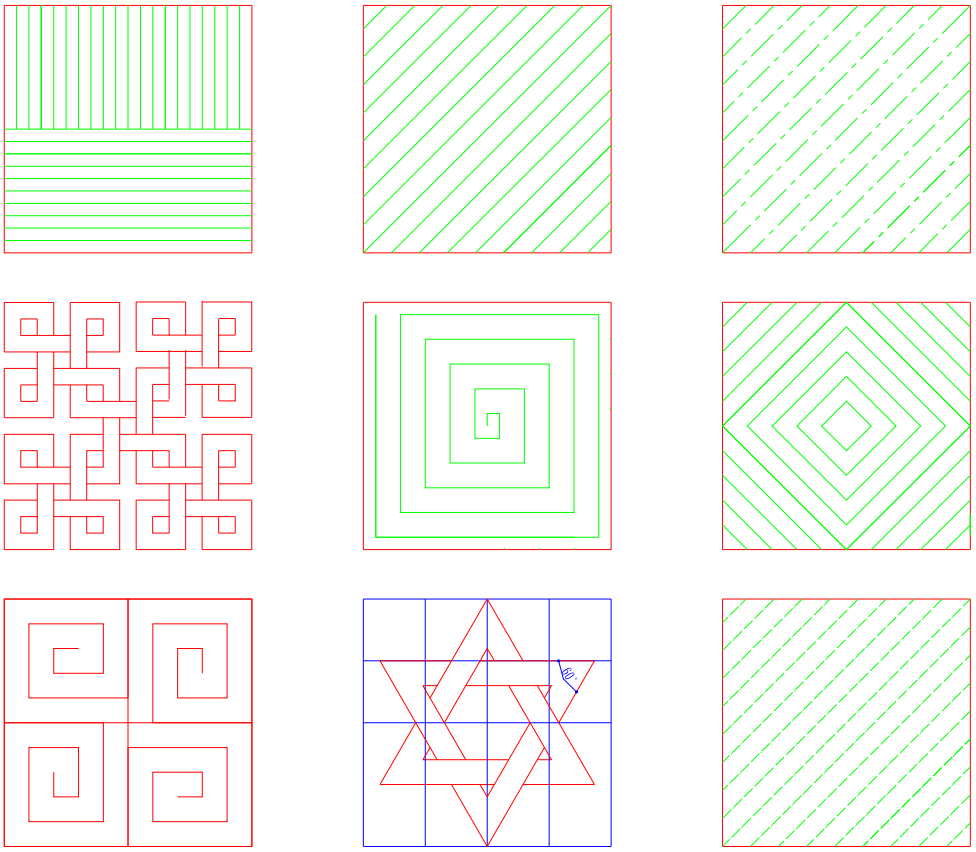

依圖例繪製水平線、垂直線、實線與虛線。

60°

題庫 2-三角板練習(同心圓)

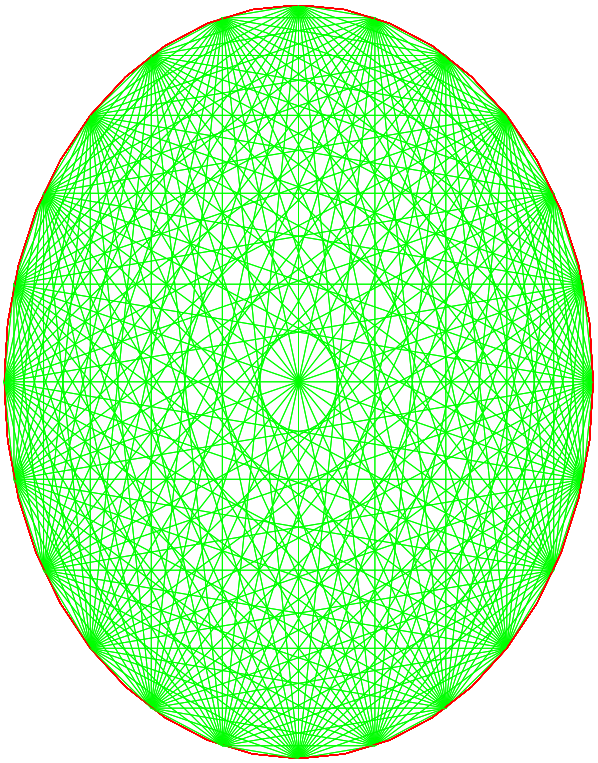

以一套三角板擺放最小角度(15°)，繪製同心圓。

題庫 3-工程字練習

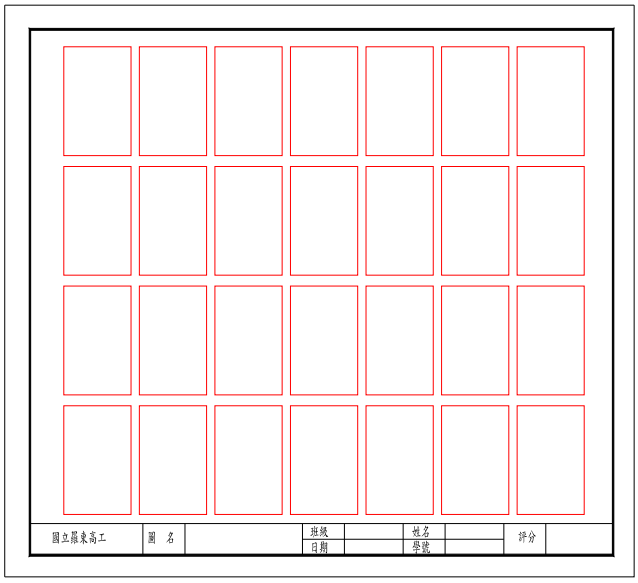

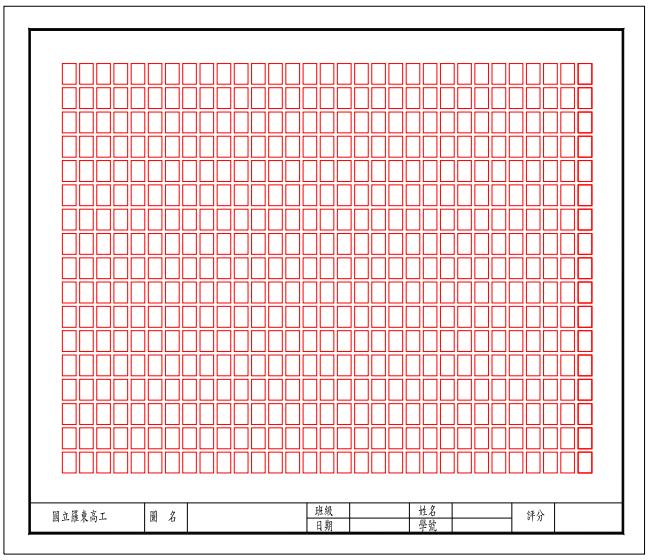

中文字體請以**等線體**書寫，範例如下：

1. 麥克筆字練習
2. 工程筆字練習